SOL Droodle Review for Algebra II

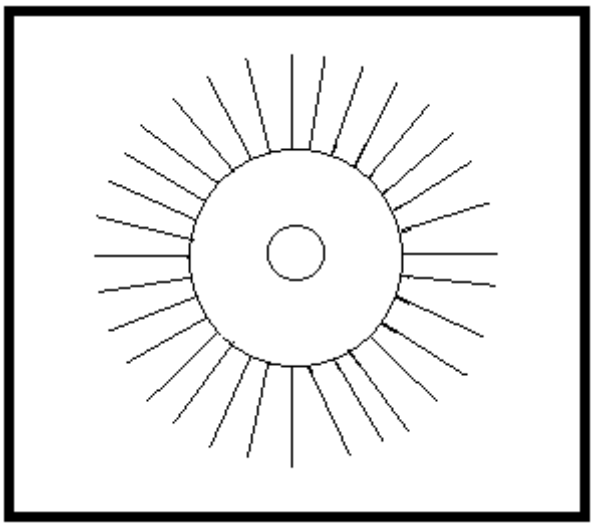

You probably thought the title of this droodle was
"An Outspoken Wheel" or maybe
"A Circular Centipede Under A Beach Umbrella"
or maybe even

"__ __ __ __

Algebra II SOL Review

1. If $q < 10$, which of the following statements is true?

A $q + 3 < 7$

B $q + 3 < 13$

C $4q > 40$

D $4q < 14$

2. Which of the following is an example of one of the associative properties?

F $(3x)y = y(3x)$

R $3a^2 + 0 = 3a^2$

O $2a(a-2) = 2a^2 - 4a$

G $(2a+1) + 2b = 2a + (1+2b)$

3. $\dfrac{x^2 - 9}{x^2 - 6x + 9} =$

C $\dfrac{1}{6x}$

A $\dfrac{1}{x-3}$

F $\dfrac{x+3}{x-3}$

E $\dfrac{x-3}{x+3}$

4. Which is equivalent to $\dfrac{\frac{1}{x}-\frac{4}{y}}{\frac{2}{x}+\frac{5}{y}}$?

A $\dfrac{x-4y}{5x+2y}$

X $\dfrac{y-4x}{2y+5x}$

I $\dfrac{x^2y^2}{(y-4x)(2y+5x)}$

S $2y^2-3xy-20x^2$

5.

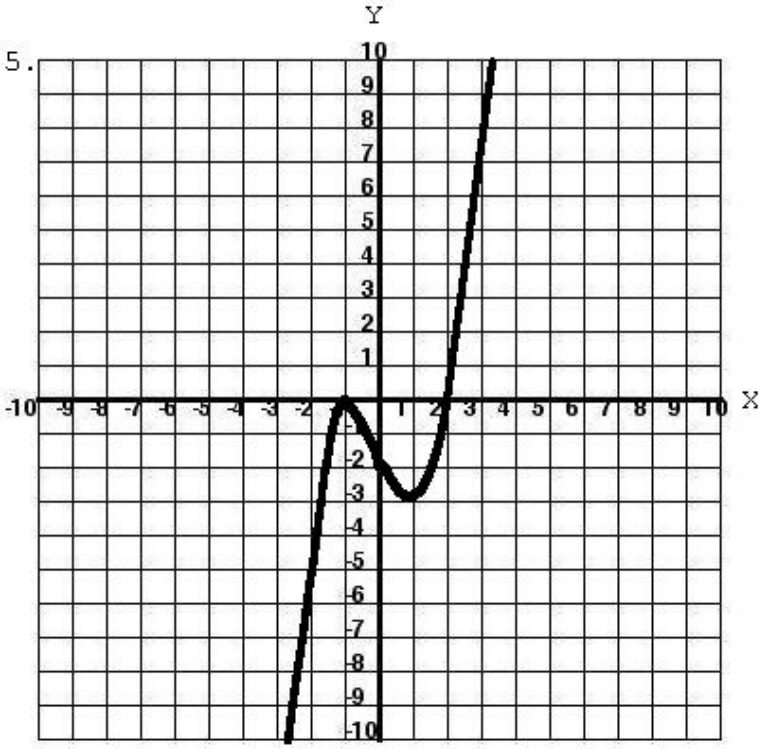

Which is an apparent zero of the function above?

C - 4
R - 2
A 0
Y 2

6. Which is equivalent to $2\sqrt{12} + 3\sqrt{3}$?

L $16\frac{1}{2}$

O $5\sqrt{15}$

H $7\sqrt{3}$

I $7\sqrt{6}$

7.

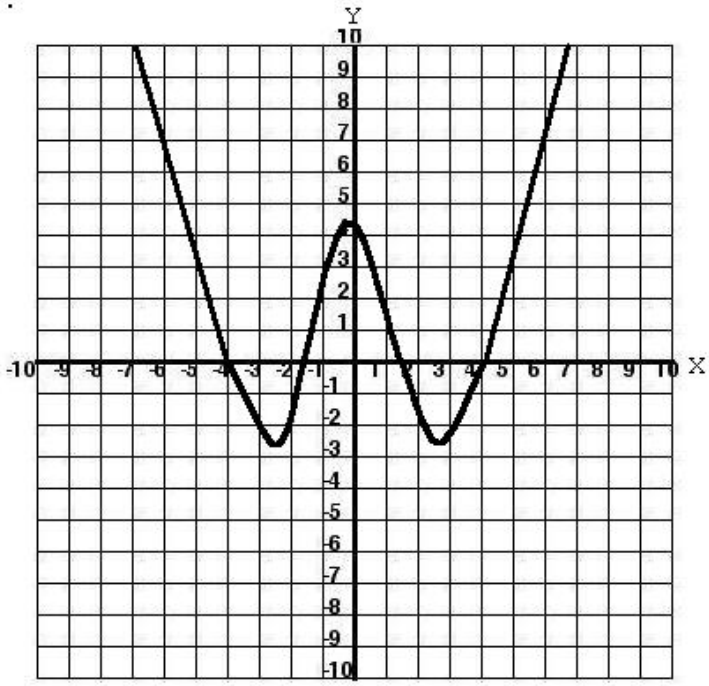

This is a portion of the graph of a polynomial function. If written in order of descending powers, which could be the first term of the polynomial?

R x^2

A x^3

I x^4

L x^5

8. What is the sum of the series defined by $\sum_{n=0}^{4}(3-2n)$?

R -5
O -3
A -1
D 0

9. Two geometric means between 2 and 54 are –

A 4 and 12
B 6 and 12
C 6 and 18
D $19\frac{1}{3}$ and $36\frac{2}{3}$

10. If $a_n = 2^{n-1}$, then $a_4 =$

U 15
N 8
I 7
T 6

11. The time it takes to travel a certain distance varies inversely as the average rate of travel. Averaging 42 miles per hour, it takes Andrea 5 hours to drive to Roanoke. If it took her 4 hours and 20 minutes to reach Roanoke on her last trip, what was her average rate of travel?

M 36.4 mi./hr
I 46.7 mi./hr
L 48.5 mi./hr
E 49.4 mi./hr

12.

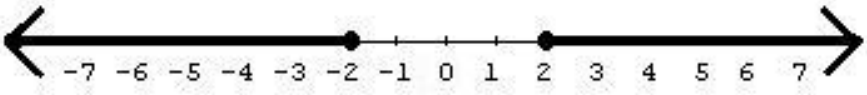

Which of the following inequalities has the solution indicated on the number line above?

I $|x| \le 2$

D $|x| \ge 2$

E $|x-2| \le 4$

N $|x+2| \ge 0$

13. Which is the solution set for $x^2 - 4x = 8$?

R $\{2 \pm 2i\}$

U $\{2 \pm 2\sqrt{3}\}$

L $\{4, 2\}$

E $\{-4, 2\}$

14. What value of y is the solution to the equation

$$\frac{4y-10}{3} + \frac{6y+8}{2} = 9 \text{ ?}$$

A $y = \frac{28}{5}$

W $y = \frac{25}{13}$

O $y = \frac{8}{5}$

L $y = \frac{23}{24}$

15. Which is the solution set for $\sqrt{x+10} = 3\sqrt{2x+3}$?

K $\left\{\frac{1}{5}\right\}$

I $\left\{\frac{1}{2}\right\}$

T $\{-1\}$

E $\{1\}$

16. Which equation is ***not*** equivalent to $\frac{1}{3} - \frac{1}{12} = \frac{1}{x}$?

H $4x - x = 12$

A $4x - 12x = 12$

L $\frac{3}{12} = \frac{1}{x}$

F $\frac{x}{3} - \frac{x}{12} = 1$

17. Which is a zero of $f(x) = x^2 + x - 6$?

O –3
N –2
E 0
S 3

18. A certain third-degree polynomial function has zeros at –3, 2, and 3.
Which could ***not*** be a factor of the expression that defines the function?

S x + 2
I x – 2
D x + 3
E x – 3

19.

$Q = \begin{bmatrix} -1 & -3 \end{bmatrix}$

$R = \begin{bmatrix} 2 \\ 1 \end{bmatrix}$

Which matrix is the product $Q \cdot R$?

Z $\begin{bmatrix} -6 \end{bmatrix}$

E $\begin{bmatrix} -5 \end{bmatrix}$

R $\begin{bmatrix} -2 & -3 \end{bmatrix}$

O $\begin{bmatrix} -2 & -6 \\ -1 & -3 \end{bmatrix}$

20. What is the solution set to the following set of equations?

$$\begin{cases} y + 2x = 2 \\ x^2 + 3y = 22 \end{cases}$$

R $\{(-8, 18) \text{ and } (2, -2)\}$

E $\{(-8, 2) \text{ and } (18, -2)\}$

A $\{(8, -14) \text{ and } (-2, 6)\}$

L $\{(-2, 2) \text{ and } (18, -8)\}$