A Turvy for Trig Applications

by David Pleacher

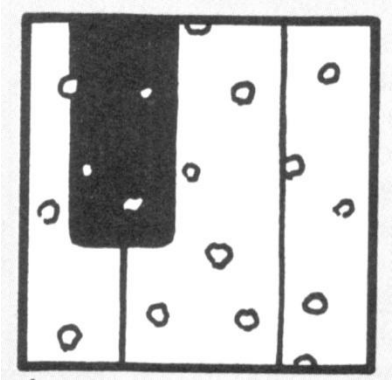

A Turvy is a Drawing which has a caption right side up
and has another caption if you turn it topsy-turvy.

<u>Caption for the picture:</u>

"__ __ __ __

octagon, six feet across. Determine the lengths of the eight sides (problem #1) and the measure of the angle between the sides (prob. #2).

___ 3.

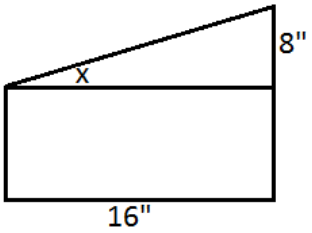

A student in my 7th period trig class was building a small greenhouse for a window. In the drawing at the right, determine the measure of angle x.

4 -

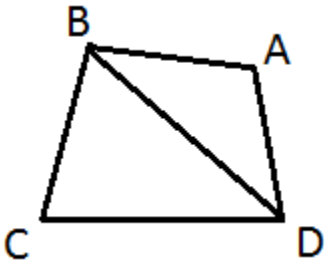

5. Mr. Pleacher has an unusually shaped garden because it is in
___ 4. the back corner of his lot. It is nearly impossible to
___ 5. see the shape of the garden from ground level, so he put in several stakes at the 4 corners of his garden (called A, B, C, and D in the diagram at the right). Then he made some measurements and drew a picture of the garden. In order to make a scaled drawing of the garden, he needed to find the measures of some angles using the Law of Cosines. Determine the measures of angle C (problem #4) and angle ABD (problem #5) using the following measurements: AB = 460", AD = 330", CD = 382", BC = 454", and BD = 610". The garden is NOT rectangular shaped and is not drawn to scale.

___ 6.

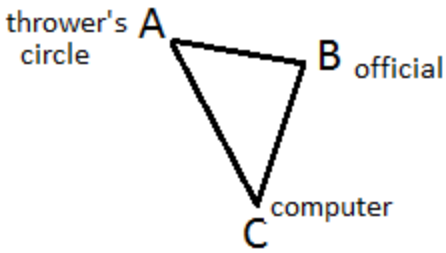

In the 1976 Olympics, a computer was introduced to measure the distances in the track and field events of shot put, discus, and javelin. The computer was positioned at C and the shot (or disc or javelin) was thrown from point A. An official would go to the point where the shot landed (this is point B in the diagram). The official had a prism at point B. The computer sent a ray of light to the prism which was returned to the computer. This gave the distance between the computer and the official and the angle at C. The computer was programmed with the Law of Cosines to give the distance of the throw. If the computer was 110 feet from the A and the computer gives a reading of BC = 70 feet and $m\angle C = 35°$, determine AB.

7 – 8. A man wants to reach a point on his house 20 feet above the ground. According to
___ 7. safety experts, a ladder should be set up by placing the bottom of the ladder
___ 8. ¼ of the length of the ladder away from the building. Determine the length of the ladder (problem #7) and the measure of the angle that the ladder makes with the ground (problem #8).

___ 9. At what angle should a paper airplane be flown so as to just clear the geometry teacher's head if the teacher is 6 feet tall and standing 15 feet away? Assume that you are throwing the plane from a height of 4 feet (while seated at your desk).

___ 10.

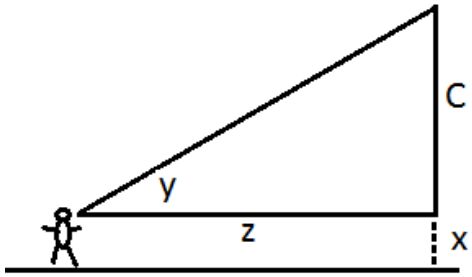

Launching Estes Solid Fuel Rockets.
The Estes Company sells a device to help you determine how high your rocket goes. It gives you the angle from the horizontal to the top of the rocket's flight. Explain ho you can figure its height H if you know the distance from the launching pad (z feet), the angle to the rocket (y degrees), and your height (x feet).

Total Height H = _____

___ 11. Determine the height of the Willis Tower in Chicago (formerly known as the Sears Tower) if the angle of elevation of its top from a point on the ground 1,177 feet from its base is 51 degrees.

___ 12. Philadelphia is 420 miles due East of Columbus, Ohio. Detroit is due North of Columbus and is N 68° W from Philadelphia. How far is Detroit from Philadelphia?

___ 13. A tennis court has a three foot high net. Standing 10 feet back from it, a ball is returned low to the ground. What is the minimum angle at which it may be returned in order to clear the net?

___ 14.

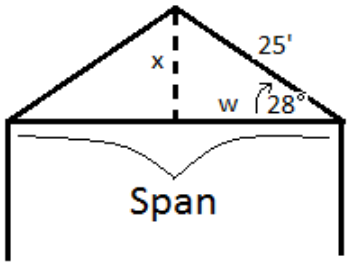

In architecture, the pitch of a roof is defined to be the ratio of the height to its span. Determine the pitch of the roof at the right.

___ 15. The Washington Monument is 555 feet high. If you look out one of the top windows at an angle of depression of 36°, determine the distance that you can see from the monument.

___ 16. If a woman 5'6" tall casts a shadow 4'9" long, determine the angle of elevation of the sun.

___ 17. A railroad track crosses a highway at an angle of 78°. A locomotive is 40 yards away from the intersection when a car is 50 yards away from the intersection. What is the distance between the train and car?

___ 18. A ship is anchored 20 miles S 25° E from a lighthouse. Determine its distance from the lighthouse after it has moved 15 miles in the direction N 60° E.

___ 19.

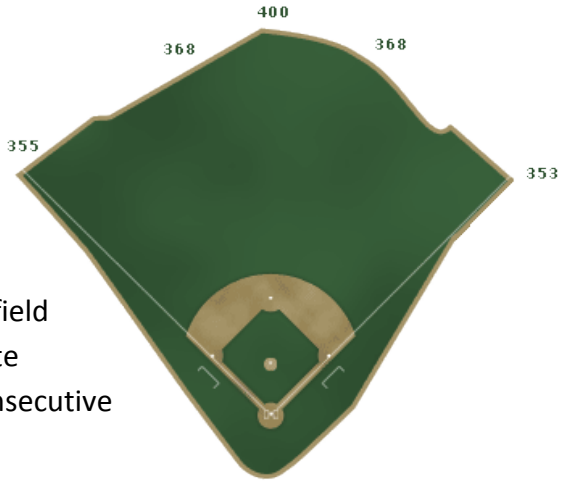

Wrigley Field, the home of the Chicago Cubs, was built in 1914, and is the second oldest ball park in the major leagues (see diagram at the right). The distance from home plate to the farthest point in straightaway center field is 400 feet. Determine the distance from that point in center field to third base. (Straightaway center field is an extension of the line drawn from home plate through second base. The distance between consecutive bases is 90 feet).

Answers: (units have been omitted)

a. 342	j. 17	s. 23.9
b. 1,453	k. 2.48	t. .27
c. H = x + z tan y	l. 135	u. 32.2
d. H = x + z sin y	m. 26.6	v. 2,001
e. 763.9	n. 49.2	w. 75.5
f. 20.7	o. 57.2	x. 74
g. 453	p. 16.7	y. 93.3
h. H = x + z cos y	q. 45	z. None of the above
i. 66.2	r. 7.6	